Name

Date

# MORE OR LESS?

Count the number of fruits then write the correct number on the circle. Compare the two numbers on the circle then choose more or less to complete the sentences.

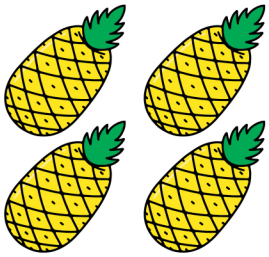

is more / less than

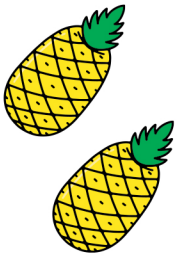

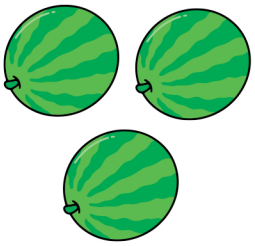

is more / less than

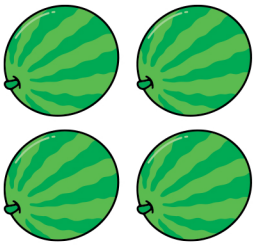

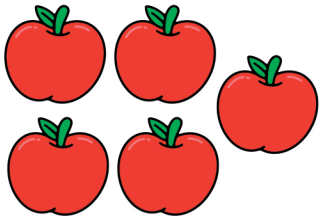

is more / less than

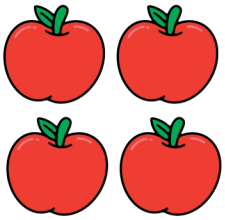

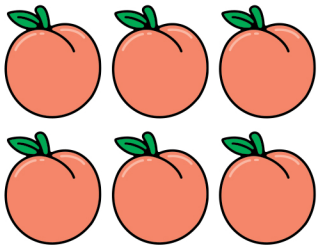

is more / less than

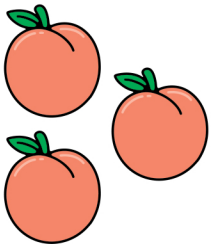

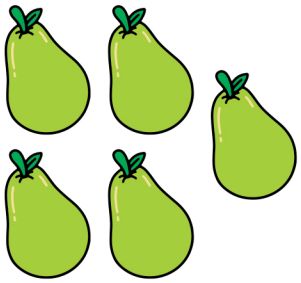

is more / less than

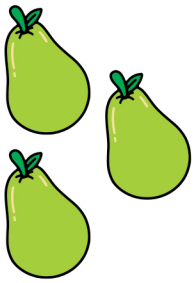